Worksheet 7

I. Compare the capacity and fill in the box with appropriate symbol <, > or = in each problem.

1)

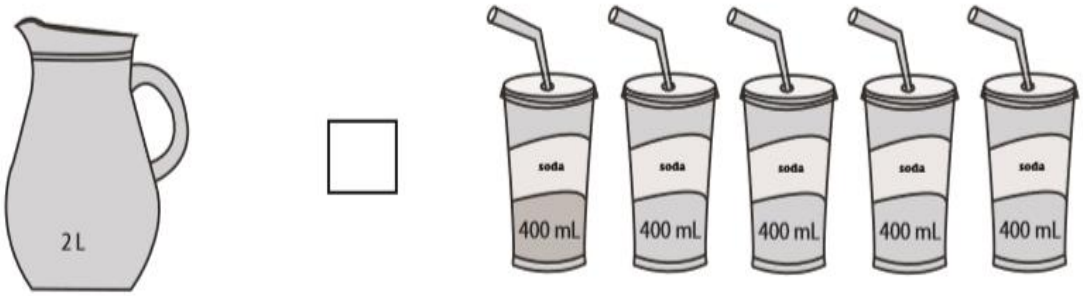

2)

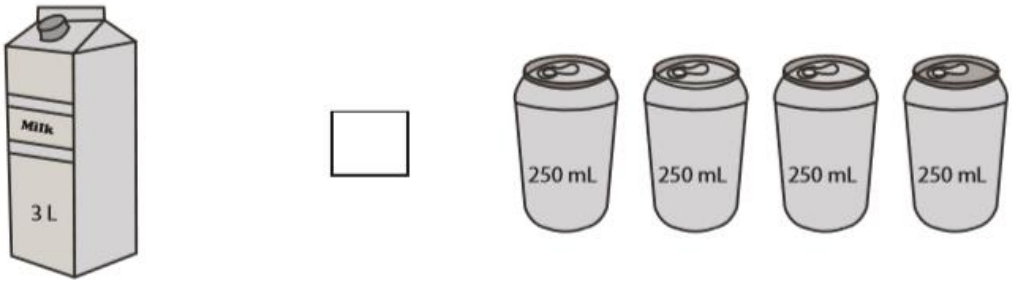

3)

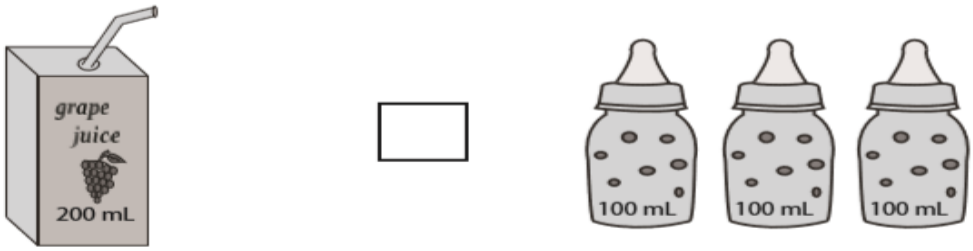

4)

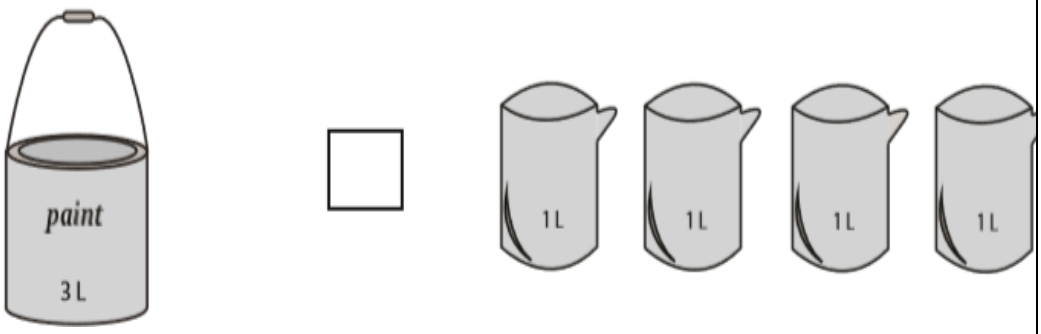

5)

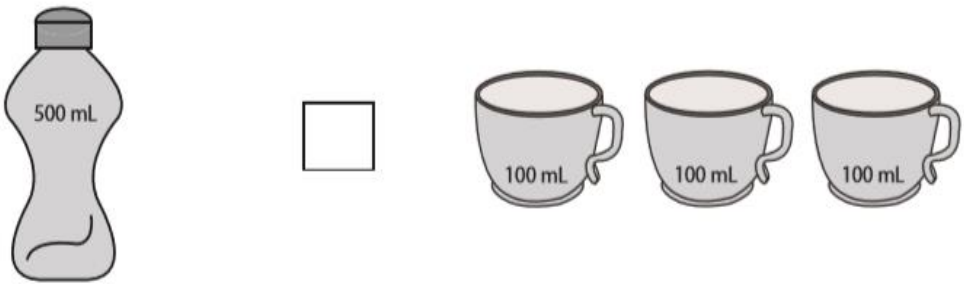